Measuring Lengths

Name _____

Use different non-standard units to measure **one** object.

This is the object I will measure:

Non-Standard Unit	My Estimate	Measurement
Unifix 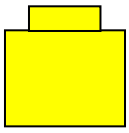		
Paper clips 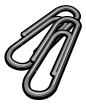		
Dice 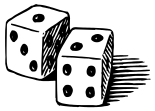		

Now choose your own units.

Why do you think the measurements were different with each unit? _____

_____

_____

Measuring Longer Lengths

Name _____

Choose a non-standard unit to measure some longer lengths.

I will use this unit to measure:

Object	My Estimate	Measurement
chair 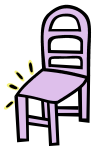		
table 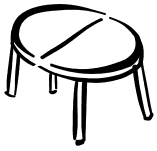		
drawers 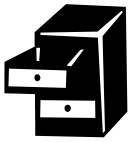		

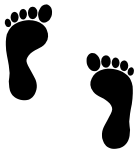

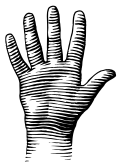

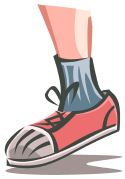

Which object was the **longest**? _____

Which object was the **shortest**? _____